68 Sixty-eight

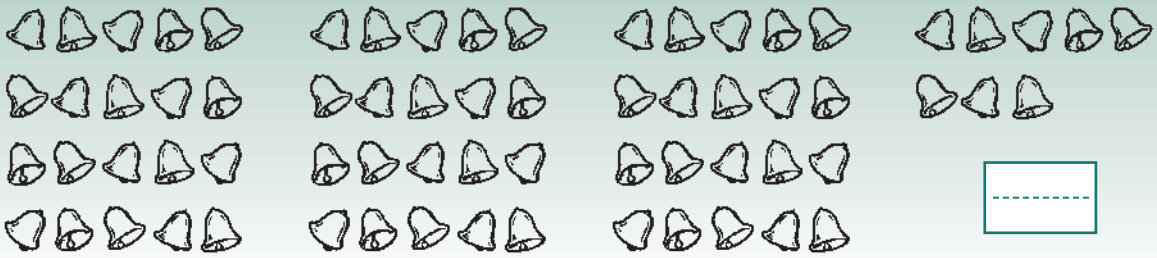

❶ **New Facts**

5 + 3 = ☐ 3 + 5 = ☐

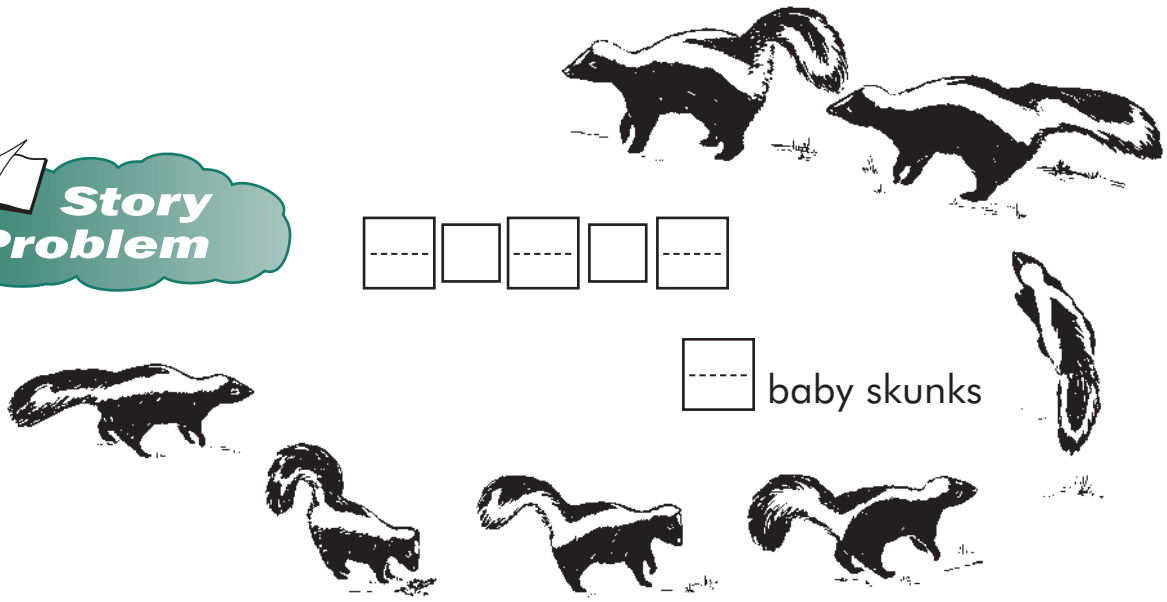

❷ **Story Problem**

☐ ☐ ☐ ☐ ☐

☐ baby skunks

❸

hundreds	tens	ones

hundreds	tens	ones

hundreds	tens	ones

hundreds	tens	ones

hundreds	tens	ones

hundreds	tens	ones

❹ **How many hands wide is your desk?** ☐ **Hands**

How many feet wide is the room? ☐ **feet**

❺ **Color $\frac{1}{2}$ of each shape.**

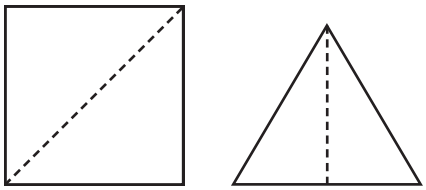

❻ **Color the left half of each shape.**

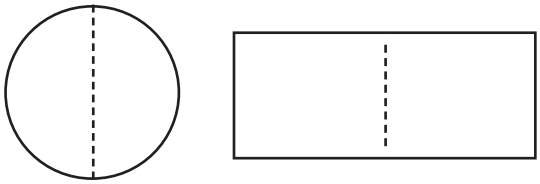

I Can Do This

❼

$3 + 5 =$ ☐	$7 - 4 =$ ☐	$2 + 4 =$ ☐	$8 - 2 =$ ☐
$6 + 2 =$ ☐	$8 - 8 =$ ☐	$2 + 6 =$ ☐	$6 - 4 =$ ☐

❽

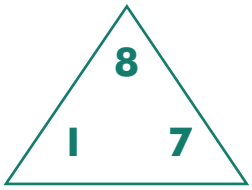

☐ ☐ ☐ ☐ ☐

☐ ☐ ☐ ☐ ☐

☐ ☐ ☐ ☐ ☐

☐ ☐ ☐ ☐ ☐

9

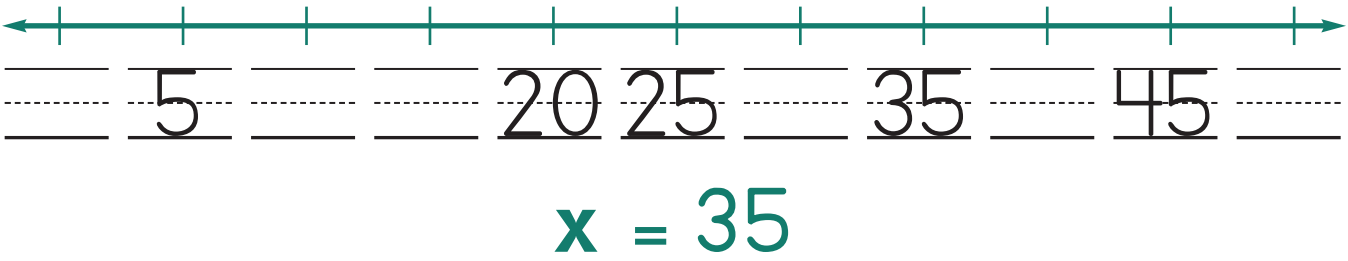

x = 35

10

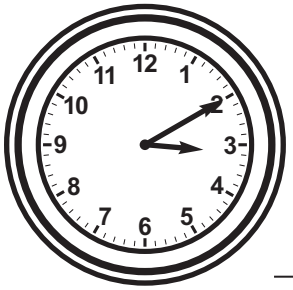

11

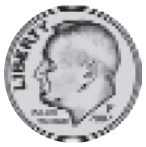

= ¢

12

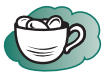

13

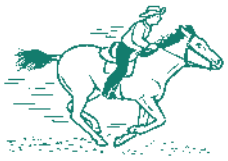

5	8	2	8
+ 2	− 6	+ 5	− 0
3	8	7	5
+ 4	− 7	− 3	+ 3

7 − 5 =

4 + 3 =

8 − 1 =

7 − 2 =

8 − 8 = 0

8 − 0 = 8

69 Sixty-nine

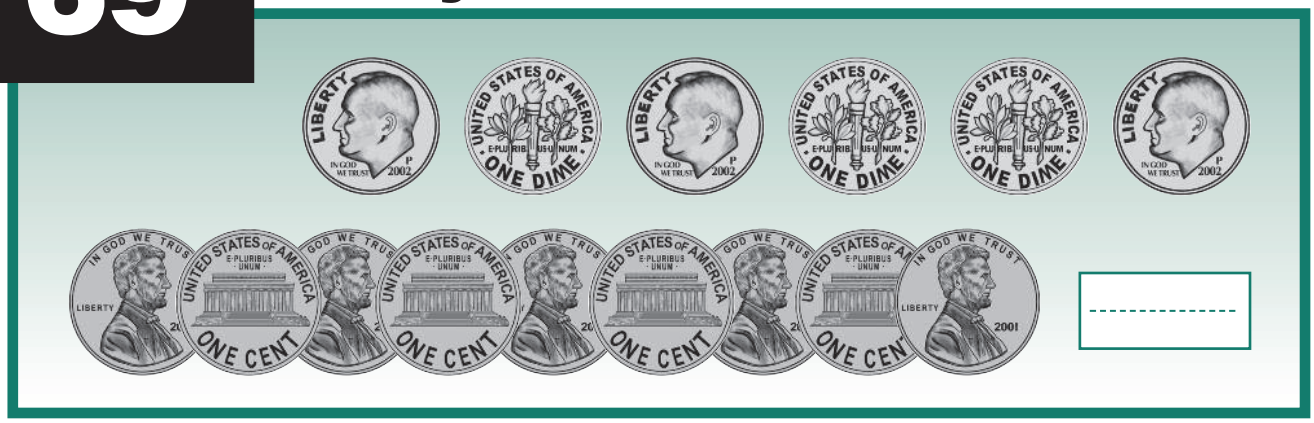

❶ **New Facts**

8 – 5 = ☐ 8 – 3 = ☐

❷ **Story Problem**

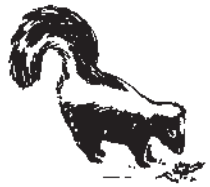

☐ ☐ ☐ ☐ ☐

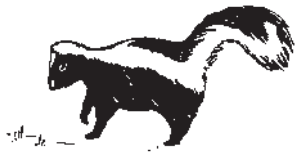

☐ baby skunks

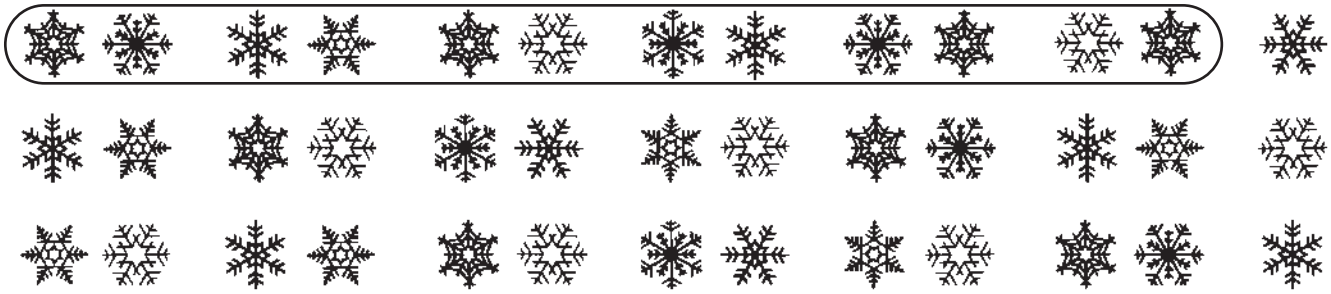

❸ **Do what your teacher tells you.**

4

○ 165	○ 178	○ 130	○ 110
○ 155	○ 107	○ 133	○ 101
○ 156	○ 187	○ 103	○ 111

I Can Do This

5

3 + 5 = ___	7 − 2 = ___	4 + 2 = ___	8 − 6 = ___
3 + 4 = ___	8 − 3 = ___	6 + 2 = ___	7 − 4 = ___

6 **Write the numbers.**

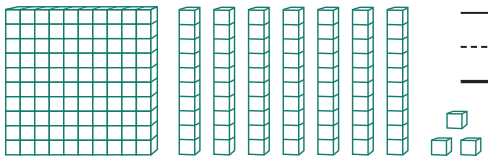

___

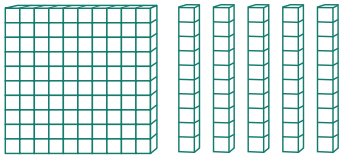

___

7

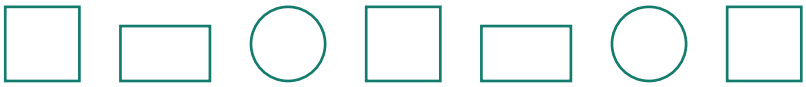

Draw the next 3 shapes in the pattern.

___ ___ ___

8

2 + 2 + 2 = ___ 3 + 1 + 3 = ___ 0 + 3 + 3 = ___

9 **Circle the number that is the greatest.**
Underline the number that is the least.

37 32 41 117 171 170

10 **Write the answers.**

$$\begin{array}{r} \_\_ \\ -\ 4 \\ \hline 2 \end{array} \qquad \begin{array}{r} 5 \\ -\ \_\_ \\ \hline 2 \end{array} \qquad \begin{array}{r} \_\_ \\ +\ 3 \\ \hline 6 \end{array}$$

11

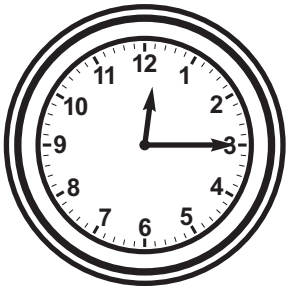

_____

12

6 – 2 = __ 5 + 3 = __ 8 – 5 = __

8 – 2 = __ 2 + 6 = __ 8 – 1 = __

8 – 7 = __ 7 – 3 = __ 4 + 3 = __

5 + 2 = __ 7 – 5 = __

6 – 3 = __

5 + 2 = 7

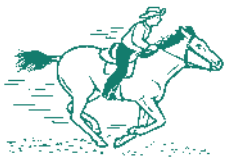

70 Seventy

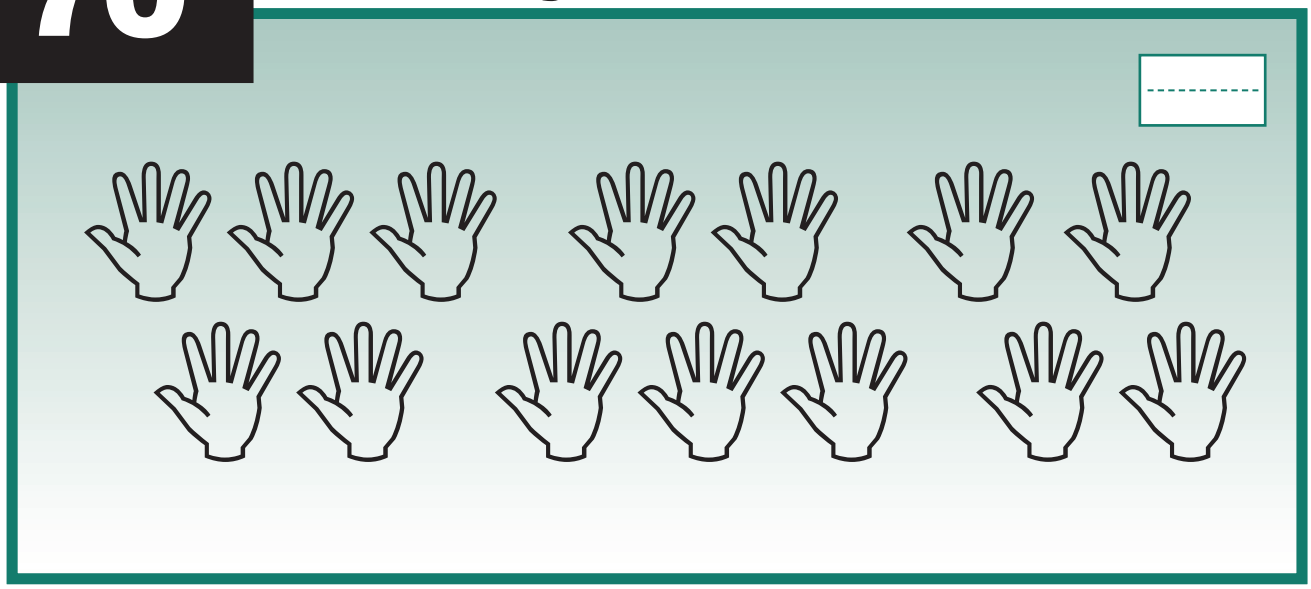

❶ **Story Problem**

potatoes

❷

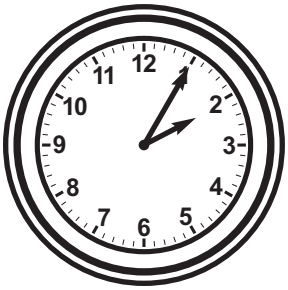

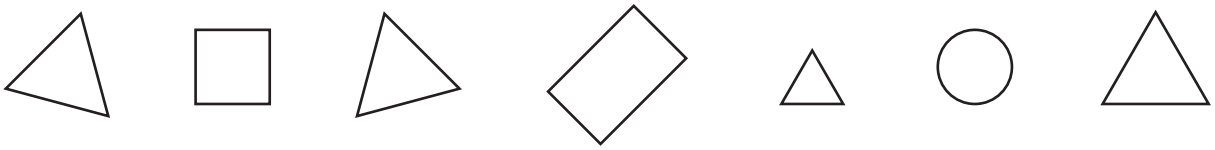

❸ **Color the congruent shapes green.**
Draw an X **on the fifth shape.**

❹

❺

0 2 4 10 18

=

❻ **Circle a group of one dozen balls.**

I Can Do This

❼

5 + 3 =	8 – 3 =	2 + 4 =	7 – 4 =
6 + 2 =	7 – 2 =	3 + 3 =	8 – 5 =

8 **Write < or >.**

191 ☐ 188

56 ☐ 71

49 ☐ 60

9 **Write < or >.**

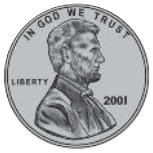

☐

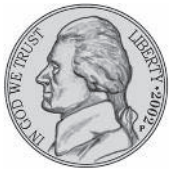

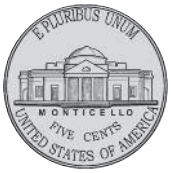

☐

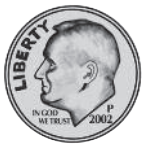

10

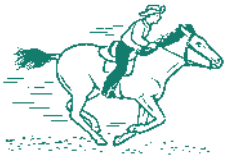

8 – 7 = ____

3 + 5 = ____

8 – 2 = ____

2 + 5 = ____

8	2	7	4
– 6	+ 6	– 5	+ 3
____	____	____	____

6	7	3	8
– 4	– 3	+ 4	– 1
____	____	____	____

8 – 1 = 7