130 One Hundred Thirty

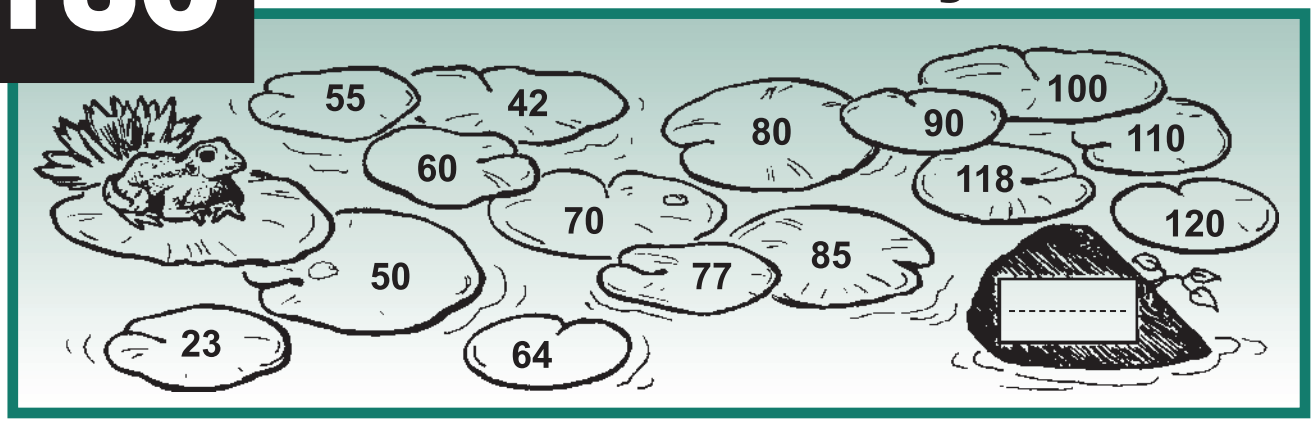

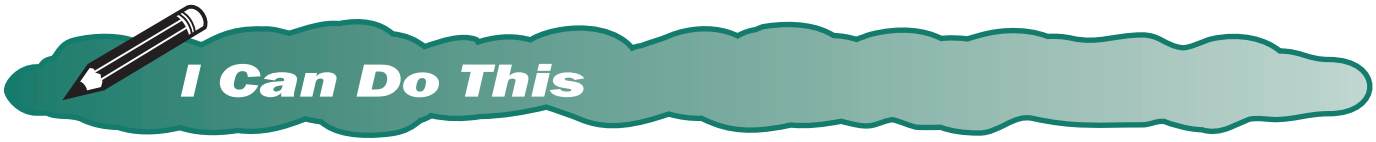

❶ **Write the sums in the columns.**

5	9	7	6	4	2
+ 5	+ 3	+ 4	+ 5	+ 4	+ 4
----	----	----	----	----	----
----	----	----	----	----	----

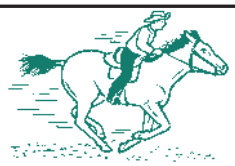

❷

12	7	11	4	12	7	11	12
– 7	+ 5	– 4	+ 8	– 5	+ 4	– 6	– 9
----	----	----	----	----	----	----	----
----	----	----	----	----	----	----	----

12 – 8 = ---- ----

8 + 4 = ---- ----

3 + 9 = ---- ----

12 – 4 = ---- ----

5 + 7 = ---- ----

12 – 3 = ---- ----

12 – 7 = ---- ----

5 + 6 = ---- ----

4 + 7 = 11

131 One Hundred Thirty-one

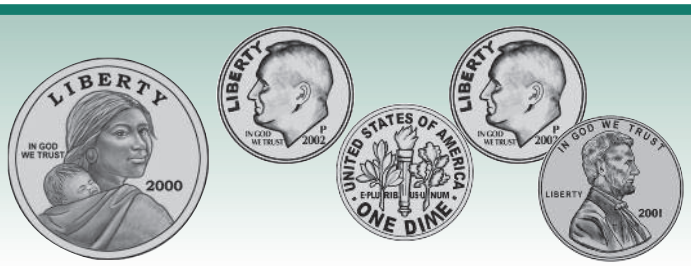

❶ **New Facts**

$6 + 6 =$ ☐

$12 - 6 =$ ☐

❷ **Do what your teacher tells you.**

3	3	1
3	2	5
+2	2	2

1	2	4
	2	1
+6	1	2

2	5	3
1	0	3
+4	2	3

4	5	1
3	0	1
+1	4	2

I Can Do This

❸

$2 + 9 =$ ☐ $12 - 6 =$ ☐ $6 + 6 =$ ☐ $11 - 7 =$ ☐

$12 - 8 =$ ☐ $5 + 7 =$ ☐ $11 - 5 =$ ☐ $8 + 3 =$ ☐

4

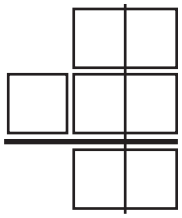

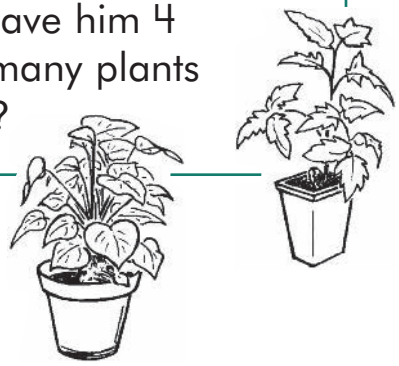

Story Problem

Uncle Bob helped Brett make a garden behind the barn. He gave him one **dozen** tomato plants. Aunt Ruth gave him 4 sweet potato plants. How many plants did he plant in his garden?

_____ plants

5 **Draw lines to match.**

circle •	• 4 angles	dozen •	• 10 cents
square •	• 3 angles	1 foot •	• 12
triangle •	• 0 angles	2 nickels •	• 12 inches

6

7	11	5	12	4	12	9	12
+4	−9	+6	−5	+8	−9	+3	−3
_____	_____	_____	_____	_____	_____	_____	_____

7

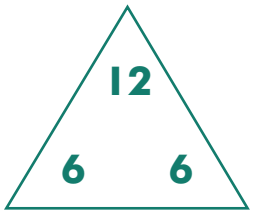

Write the related facts.

_____

_____

8 **Color $\frac{2}{4}$ of each shape.**

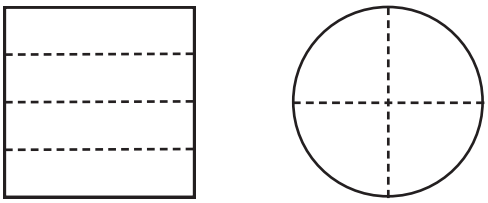

Which object has $\frac{1}{4}$ shaded?

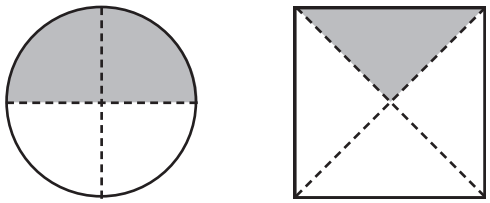

○ ○

9 **Write <, >, or =.**

655 ☐ 652 303 ☐ 300 512 ☐ 521

10

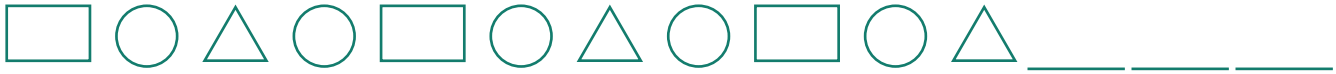

Draw the next 3 shapes in the pattern.

11

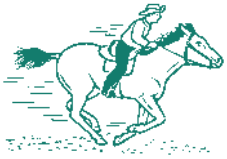

11 − 4 = ___ 6 + 5 = ___ 12 − 7 = ___ 7 + 5 = ___

3 + 9 = ___ 12 − 4 = ___

8 + 4 = ___ 11 − 6 = ___

11 − 7 = 4

132 One Hundred Thirty-two

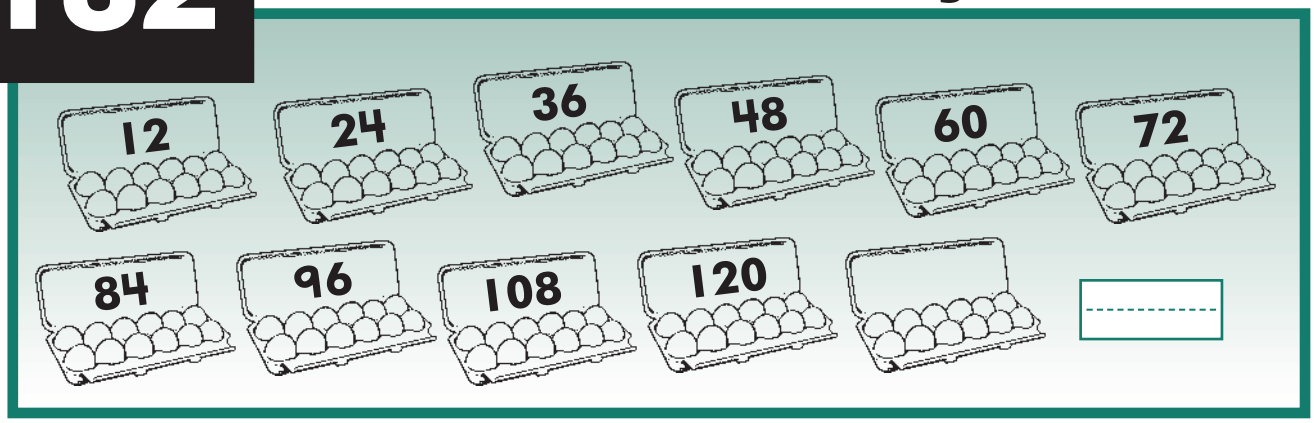

❶ 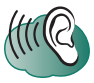

_____ _____ _____ _____ _____ _____

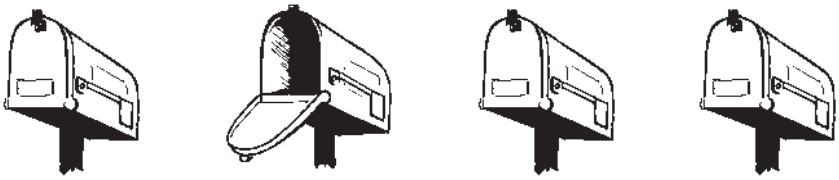

❷ **What part of the mailboxes are open?**

$\frac{3}{4}$ ○ $\frac{1}{4}$ ○ $\frac{2}{4}$ ○

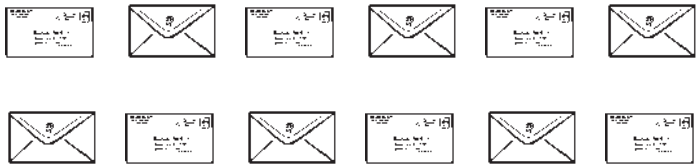

❸ **Circle $\frac{1}{2}$ of the envelopes. Write the answers.**

6 + 6 = _____

$\frac{1}{2}$ of 12 = _____

I Can Do This

4

6 + 6 = ____ ____

12 – 7 = ____ ____

8 + 4 = ____ ____

11 – 2 = ____ ____

12 – 5 = ____ ____

3 + 8 = ____ ____

12 – 3 = ____ ____

9 + 3 = ____ ____

5 **Story Problem**

Bill went fishing with his father. Bill caught 24 bluegills and his father caught 34. How many fish did they catch altogether?

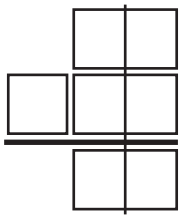

____ ____ fish

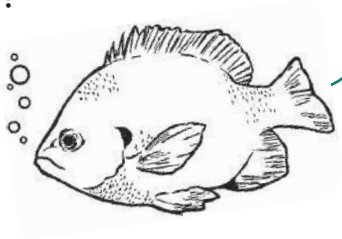

6

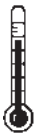

____ ____ ____

7

12	6	11	7
– 6	+ 6	– 8	+ 4
____	____	____	____
12	3	11	6
– 9	+ 9	– 6	+ 5
____	____	____	____

8

5 2 + 4	6 + 6	8 5 9 − 1 2 6	6 3 1 0 + 5	4 2 0 2 2 2 + 1 5 4

9 **Finish the facts.**

+ 7 11	11 − 3	11 − 5	+ 6 11	+ 3 12	8 + 12

10

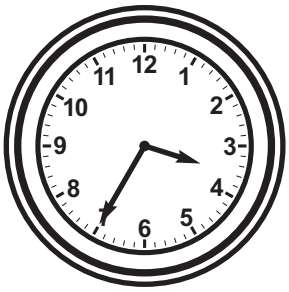

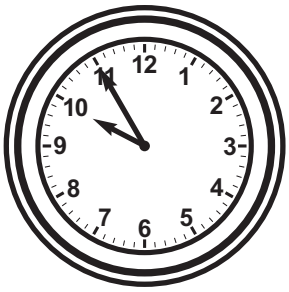

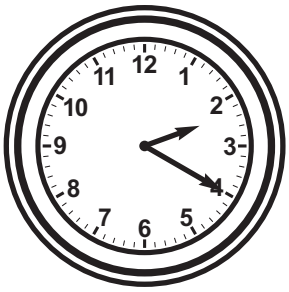

What time is it?

11

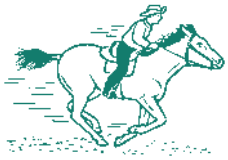

11 − 4 = 5 + 6 = 12 − 8 = 5 + 7 =

4 + 8 = 12 − 4 =

7 + 5 = 11 − 5 =

7 + 4 = 11

133 One Hundred Thirty-three

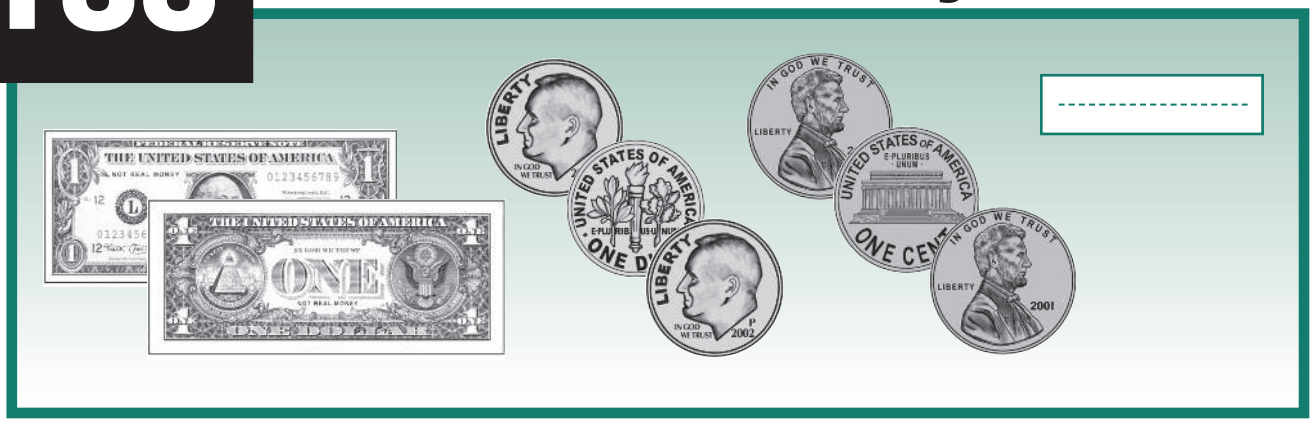

❶ New Facts

$9 + 4 = \square$

$4 + 9 = \square$

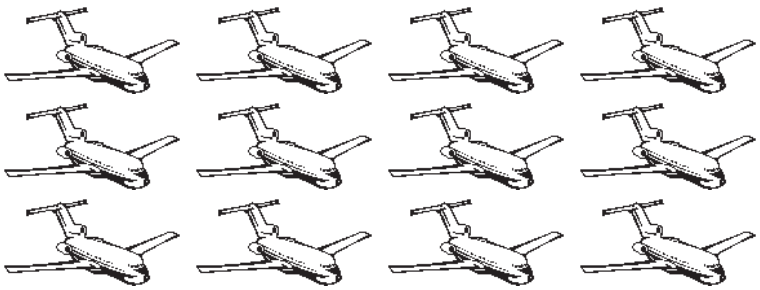

❷ **Do what your teacher tells you.**

$6 + 6 = \frac{\_\_\_}{\_\_\_}$

$\frac{1}{2}$ of 12 $= \frac{\_\_\_}{\_\_\_}$

❸ **Write the numbers.**

1 dozen $= \frac{\_\_\_}{\_\_\_}$

$\frac{1}{2}$ dozen $= \frac{\_\_\_}{\_\_\_}$

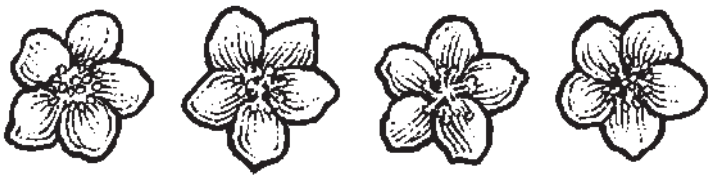

❹ **Color $\frac{3}{4}$ of the flowers.**

5 **Exchange the ones for tens and ones.**

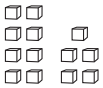 = ____ tens + ____ ones

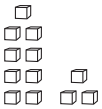 = ____ tens + ____ ones

I Can Do This

6

12	6	11	8	12	7	11	5
−6	+6	−9	+3	−5	+5	−5	+6
____	____	____	____	____	____	____	____

7

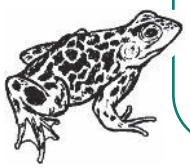

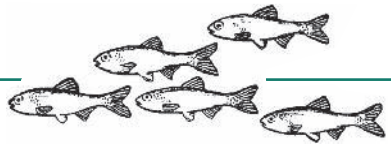

Story Problem

At the stream, Susan and her brothers caught five frogs and seven minnows. How many did they catch altogether?

____ ____ animals

8 **Write <, >, or =.**

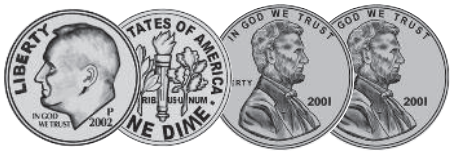

☐

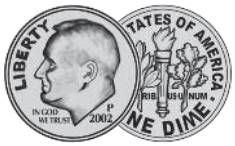

9

11 − 3 =	6 + 5 =	12 − 9 =	4 + 8 =
9 + 4 =	12 − 7 =	9 + 3 =	11 − 4 =

10 **Use your ruler. Draw a line 8 centimeters long.**

11

386 − 42	301 + 57 + 23	234 + 735	597 − 454	54 + 3

12

11 − 6	3 + 9	12 − 4	8 + 4
12 − 8	4 + 9	12 − 3	5 + 7

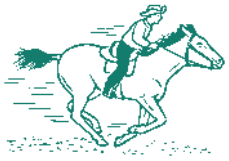

11 − 4 = 7